Aim: To count objects accurately, to record numbers 0-20+.

Can you count and write numbers to / past 20?

Fill in and complete the number square:

0	1		3		5			8	
10		12			15				19
	21	22	23	24	25	26	27	28	29

Draw 20 dolls or cars:

Count and write the numbers:

☺ ☺ ☺ ☺ ☺ ☺ ☺ ☺	8
☆ ☆ ☆ ☆ ☆ ☆ ☆ ☆ ☆ ☆ ☆ ☆ ☆	13
☺ ☺ ☺ ☺ ☺ ☺ ☺ ☺ ☺ ☺ ☺ ☺ ☺ ☺ ☺	15
☆☆☆☆☆ ☆☆☆☆☆ ☆☆☆☆☆ ☆☆	
☺ ☺ ☺ ☺ ☺ ☺ ☺ ☺ ☺ ☺ ☺ ☺ ☺ ☺ ☺ ☺ ☺	