© MathSphere P.O. Box 1234 Worthing BN14 7YX www.mathsphere.co.uk

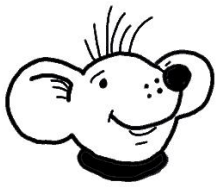

Puzzle time

Seven up!

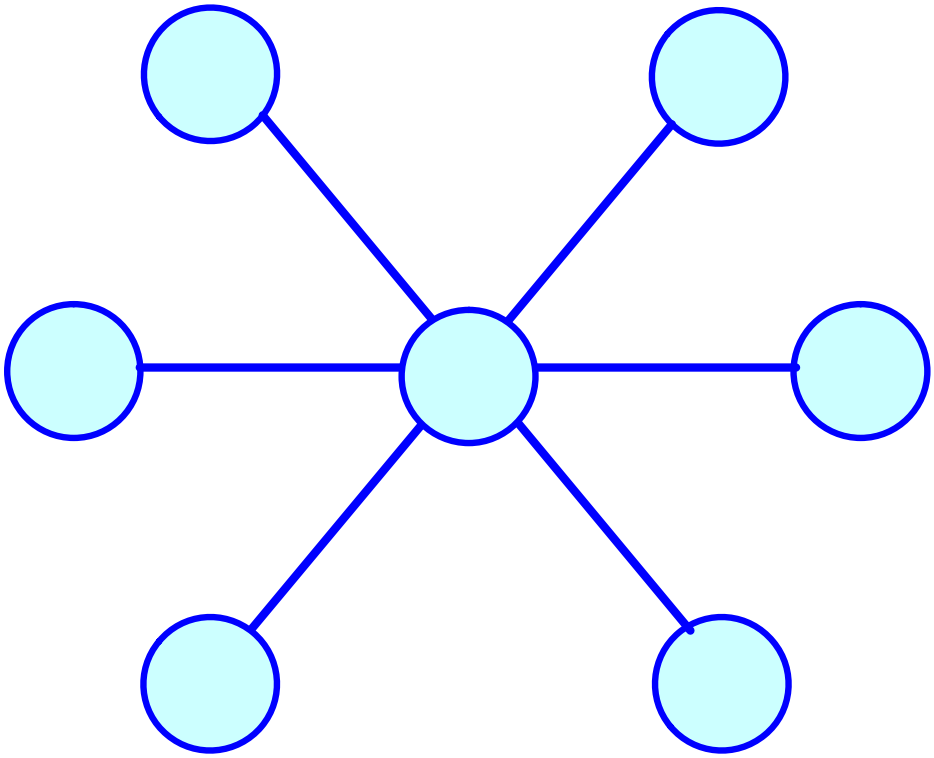

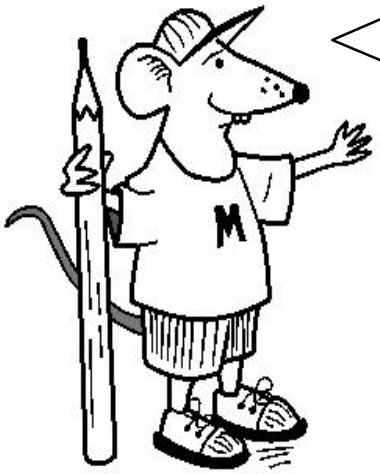

Put the numbers

1, 2, 3, 4, 5, 6 and 7

in the circles so that each straight line of three numbers adds up to the same total.

Find the answer on the next page.

© MathSphere P.O. Box 1234 Worthing BN14 7YX www.mathsphere.co.uk

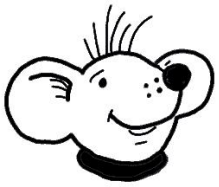

Puzzle time

Seven-up!

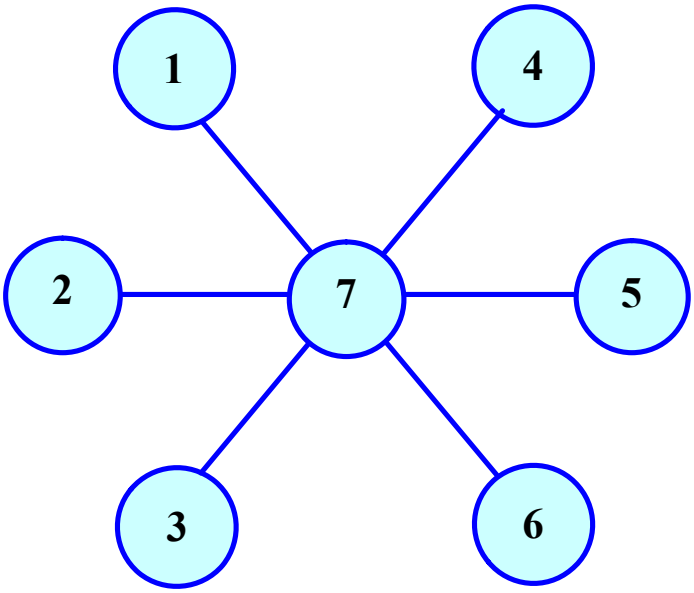

These lines all add up to 14

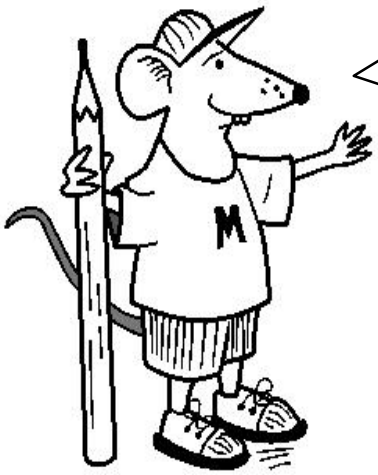

I expect you found this one not too tricky. And no wonder! There were several different ways of doing it!

Amazing eh, but you could have 7 in the middle, or 4 or even 1.

I've shown you one way above, can you work out others?